Predicting Patterns Chart

Pattern	Next Term and Rule
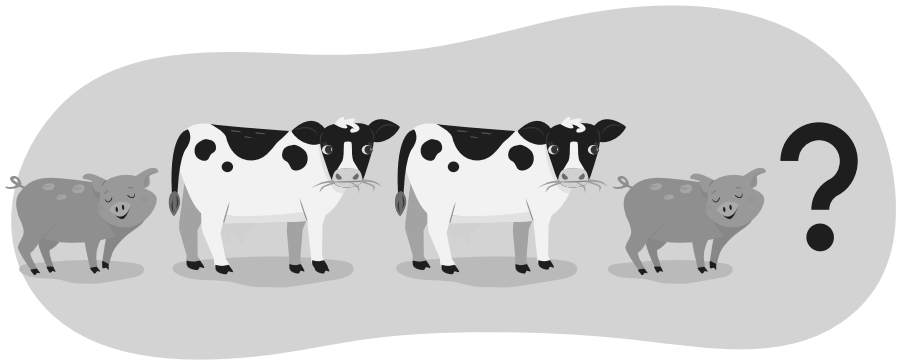	What is the next term in the pattern? What is the pattern rule?
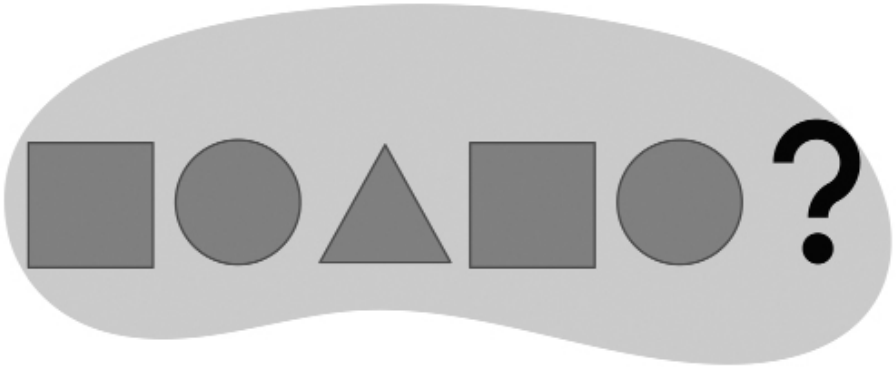	What is the next term in the pattern? What is the pattern rule?

Predicting Patterns Chart

Pattern	Next Term and Rule
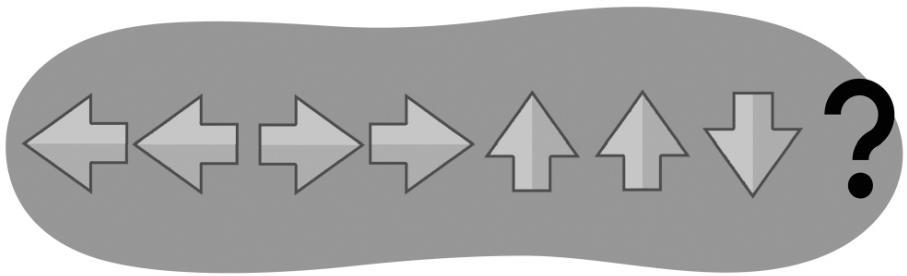	What is the next term in the pattern? What is the pattern rule?
7, 6, 5, 4, 3, ?	What is the next term in the pattern? What is the pattern rule?

Predicting Patterns Chart

Pattern	Next Term and Rule
3, 5, 7, 8, 10, ?	What is the next term in the pattern? What is the pattern rule?