Table of Three-Dimensional Objects: Faces, Vertices, and Edges

	Faces (How many? What shape?)	Number of vertices	Number of edges
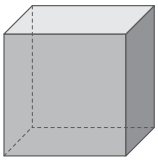			
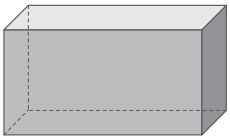			
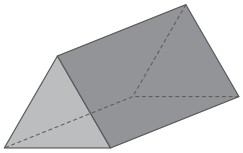			
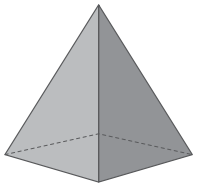			

Table of Three-Dimensional Objects: Faces, Vertices, and Edges

	Faces (How many? What shape?)	Number of vertices	Number of edges
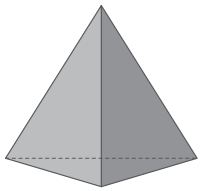			
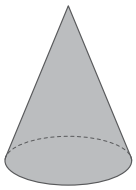			
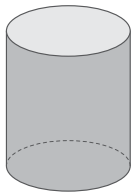			
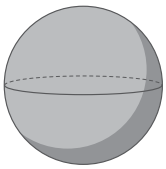			