Answer Table of Three-Dimensional Objects: Faces, Vertices, and Edges

	Faces (How many? What shape?)	Number of vertices	Number of edges
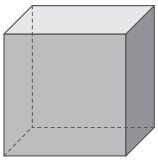	6 squares	8	8
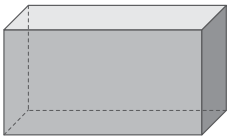	6 rectangles (3 sets of 2 congruent rectangles)	8	8
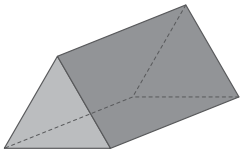	2 triangles, 3 rectangles	6	9
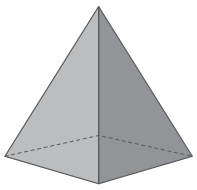	1 square, 4 triangles	5	8

Answer Table of Three-Dimensional Objects: Faces, Vertices, and Edges

	Faces (How many? What shape?)	Number of vertices	Number of edges
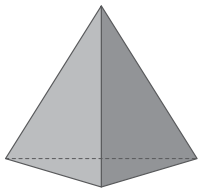	4 triangles	4	6
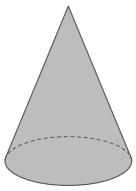	1 circle	1	1
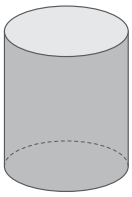	2 circles	0	2
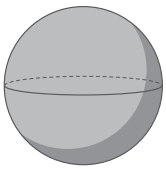	0	0	0